Name _____

April Showers

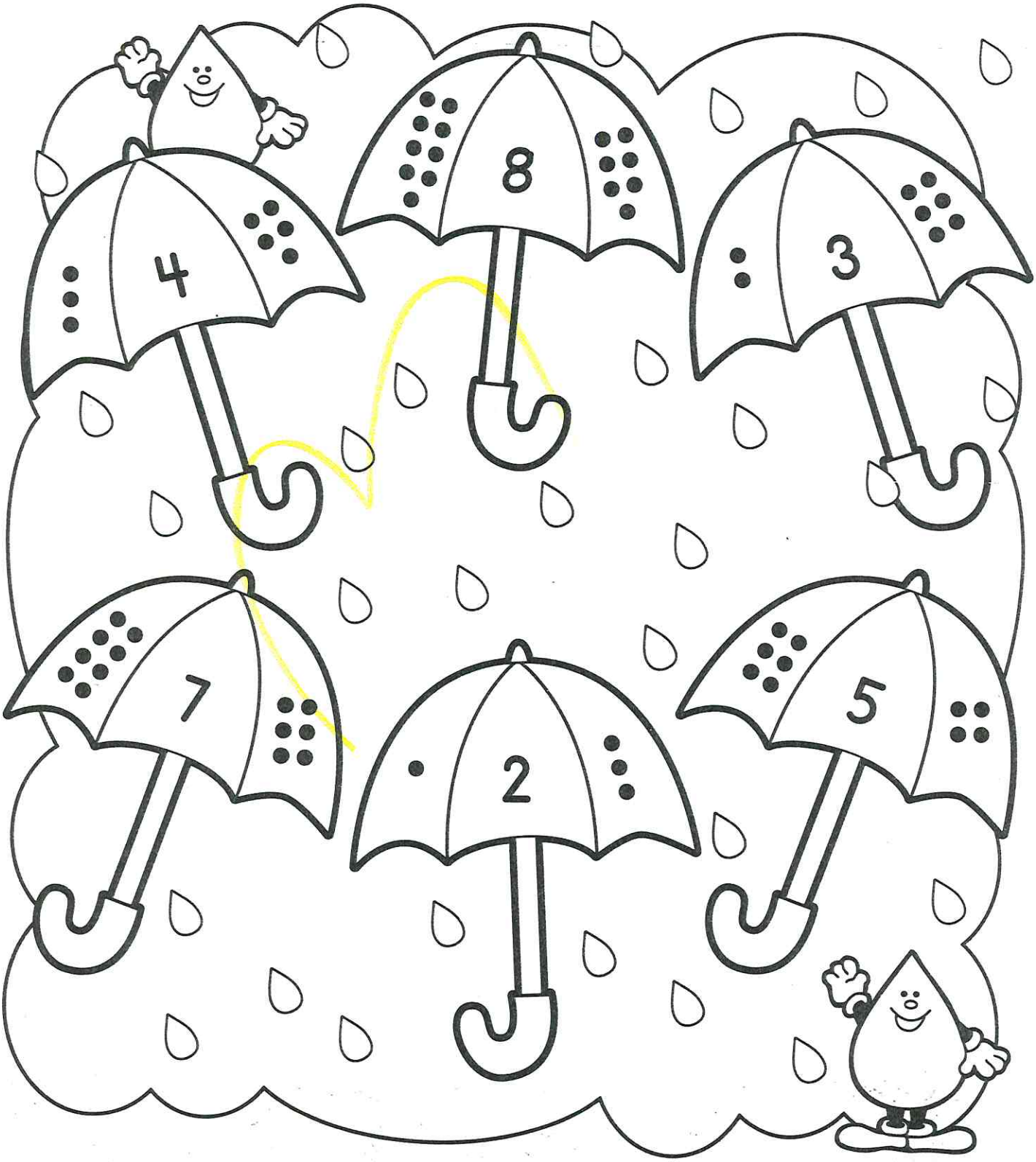

Read the number.

Color the set with more.

Name: _____

Write the missing numbers.

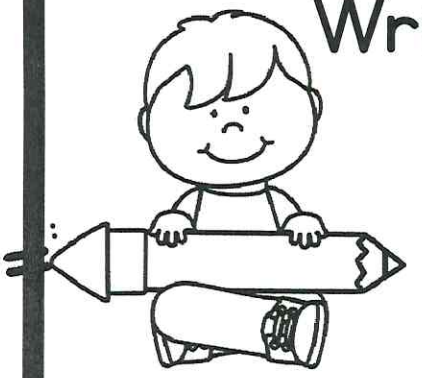

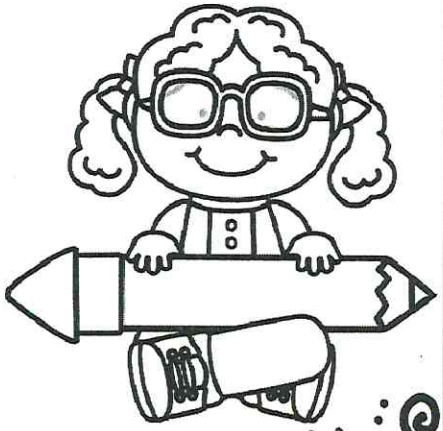

1 2 ____ 4

5 ____ 7 8

____ 10 11 ____ 13

14 ____ 16 17

____ 19 20 ____

© Apples to Applique

Name _____

I can make the numbers from 11-19 by telling that I have ten and ___ more.
(CC.K.NBT.1)

Directions: Count the base ten blocks in each box. Circle the number that is shown.

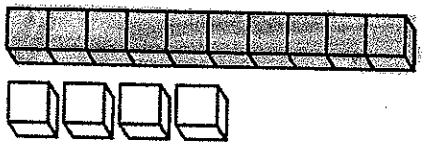

13 14 15

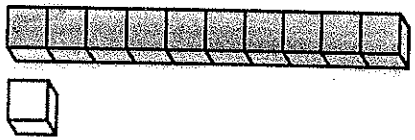

11 12 10

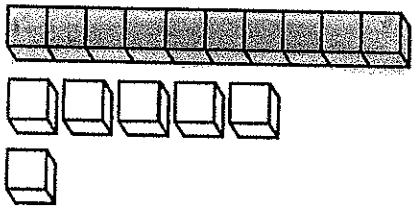

16 15 17

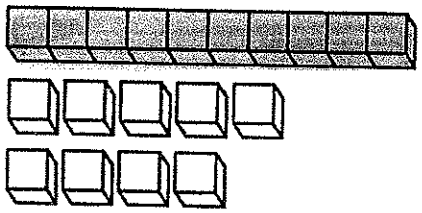

17 18 19

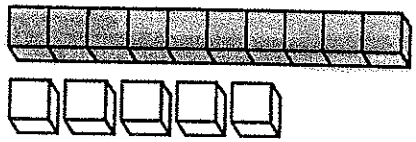

14 16 15

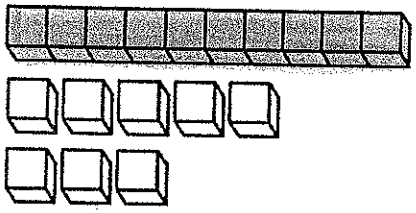

18 17 19

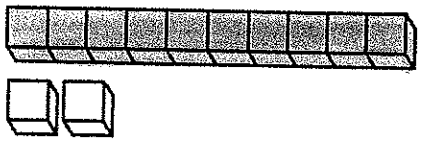

11 12 13

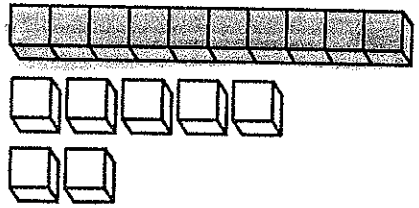

18 16 17

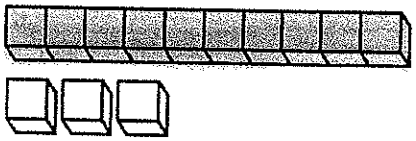

12 13 14

Julie Shope © 2013

Name _____

I can make the numbers from 11-19 by telling that I have ten and ___ more.
(CC.K.NBT.1)

Directions: Count the base ten blocks in each box. Circle the number that is shown.

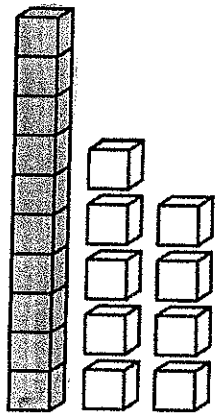 19 18	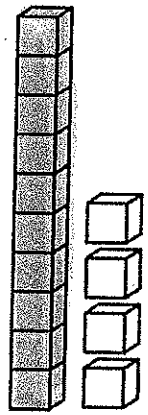 14 13	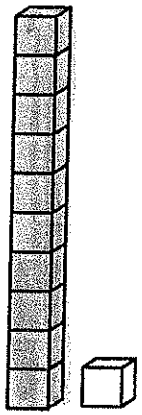 11 10	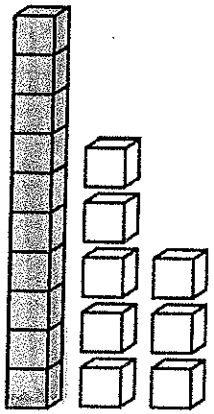 17 18	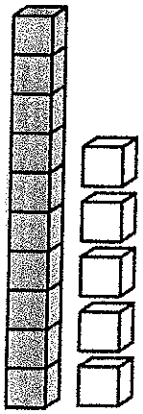 15 14
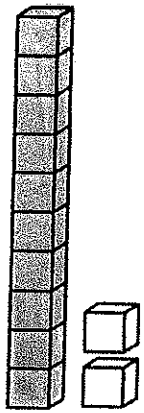 13 12	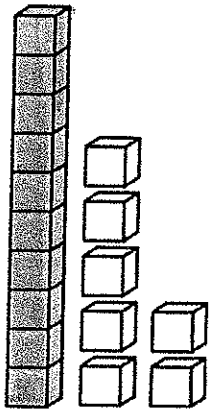 17 16	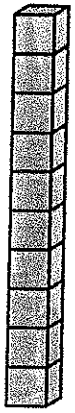 10 11	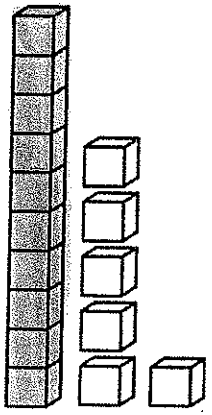 17 16	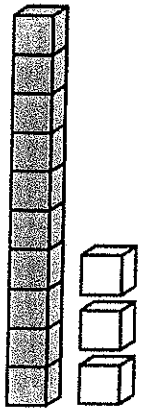 13 14

Julie Shope © 2013

Name _____

Bessie's Blooms

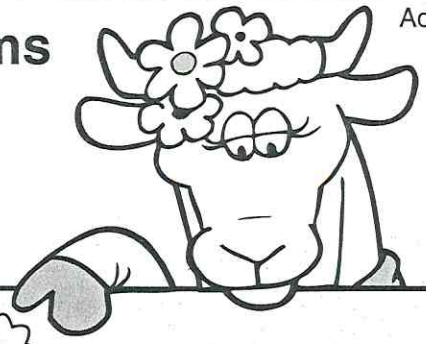

Write how many are in each set.
Add.

_____ + _____ = _____	_____ + _____ = _____
_____ + _____ = _____	_____ + _____ = _____
_____ + _____ = _____	_____ + _____ = _____
_____ + _____ = _____	_____ + _____ = _____
_____ + _____ = _____	_____ + _____ = _____

Name: _____

Fill in the five-frame to equal five. Write the number sentence.

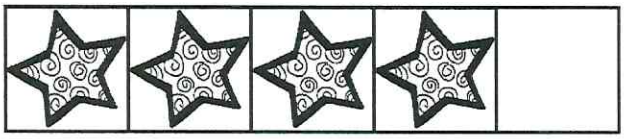

_____ + _____ = 5

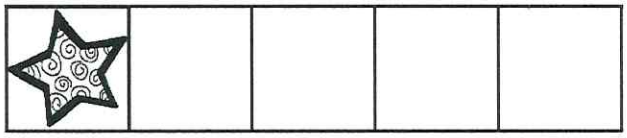

_____ + _____ = 5

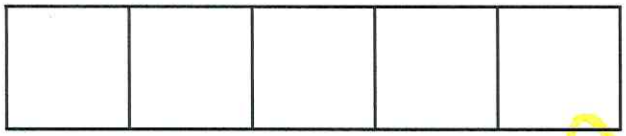

_____ + _____ = 5

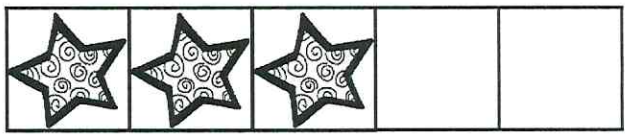

_____ + _____ = 5

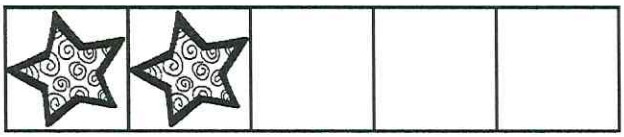

_____ + _____ = 5

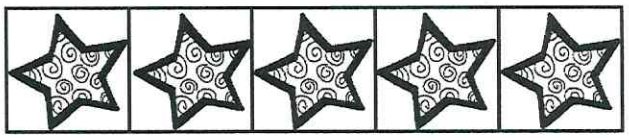

_____ + _____ = 5

© Apples to Applique

Butterfly Sets

Write how many in the set.
Add.

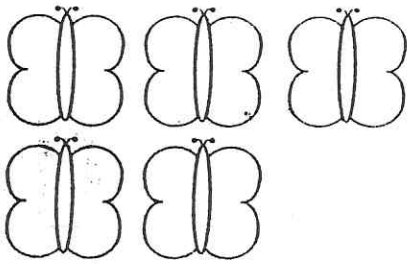

3
+ 2

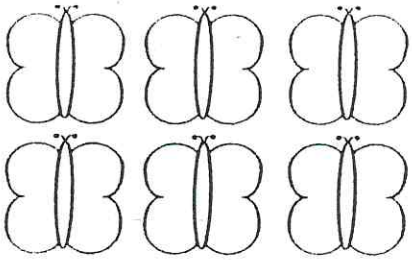

3
+ 3

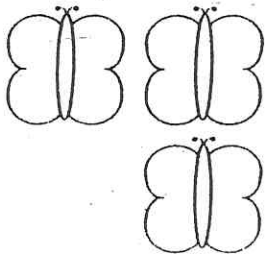

2
+ 1

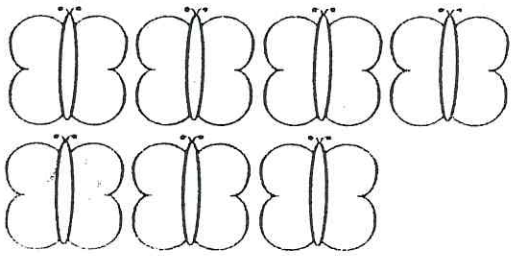

4
+ 3

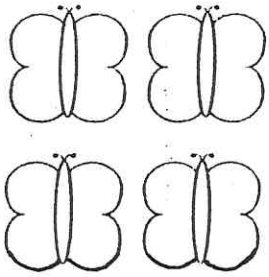

2
+ 2

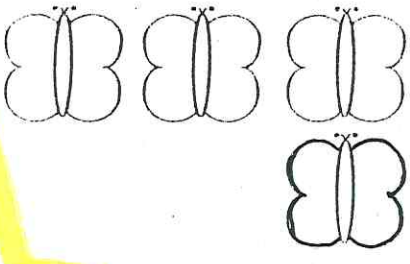

3
+ 1

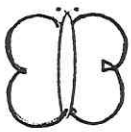

1
+ 0

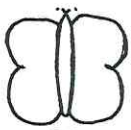

1
+ 1

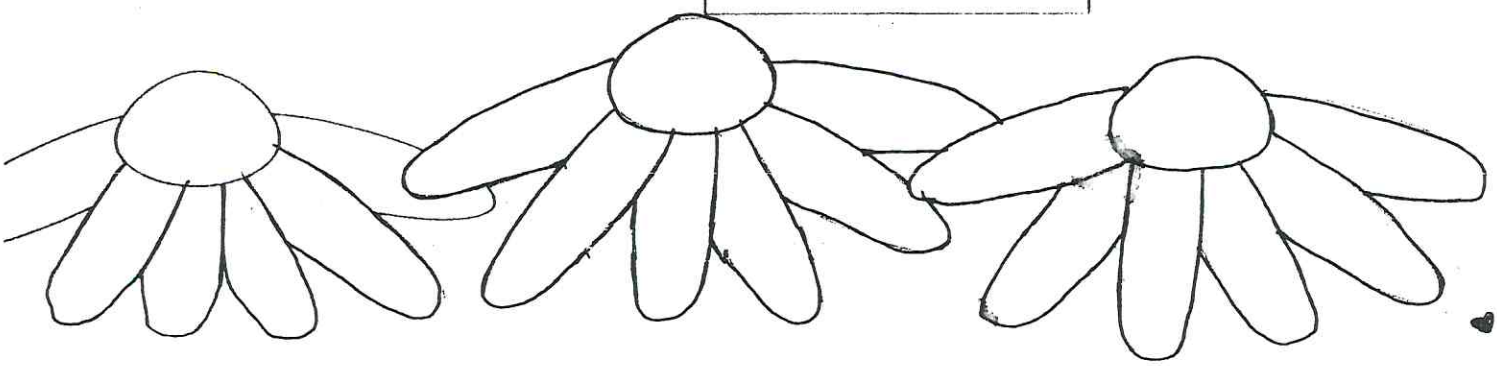

Bonus Box: Draw two sets of butterflies and write an addition fact.

Name_____

Addition
Adding to 10

Plenty of Petals

Add.

Write the answer.

2 + 4 =

5 + 3 =

7 + 3 =

1 + 6 =

2 + 3 =

2 + 8 =

5 + 5 =

6 + 3 =

7 + 1 =

3 + 4 =

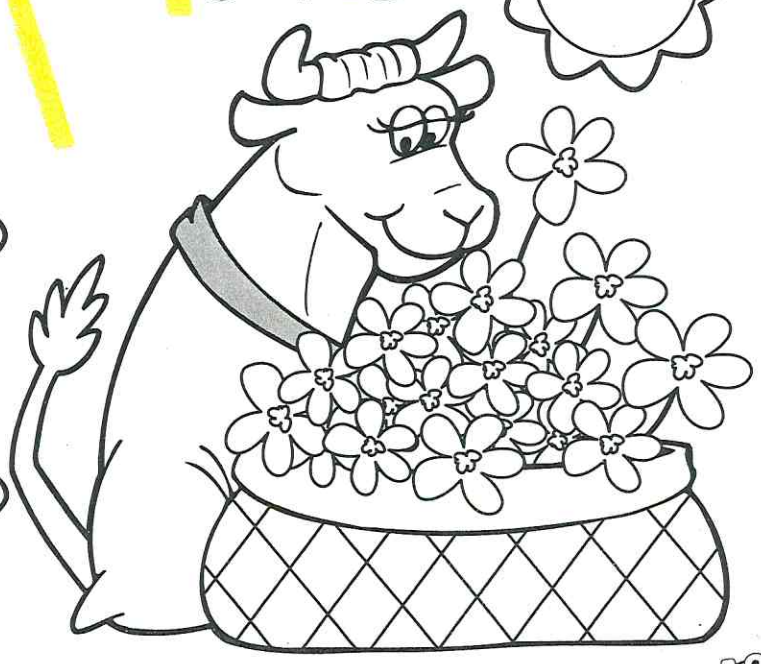

How Many Bumble Bees Are Left?

Name: _____ Date: _____

Draw out the total amount of bees and record the number of bees in each honeycomb.

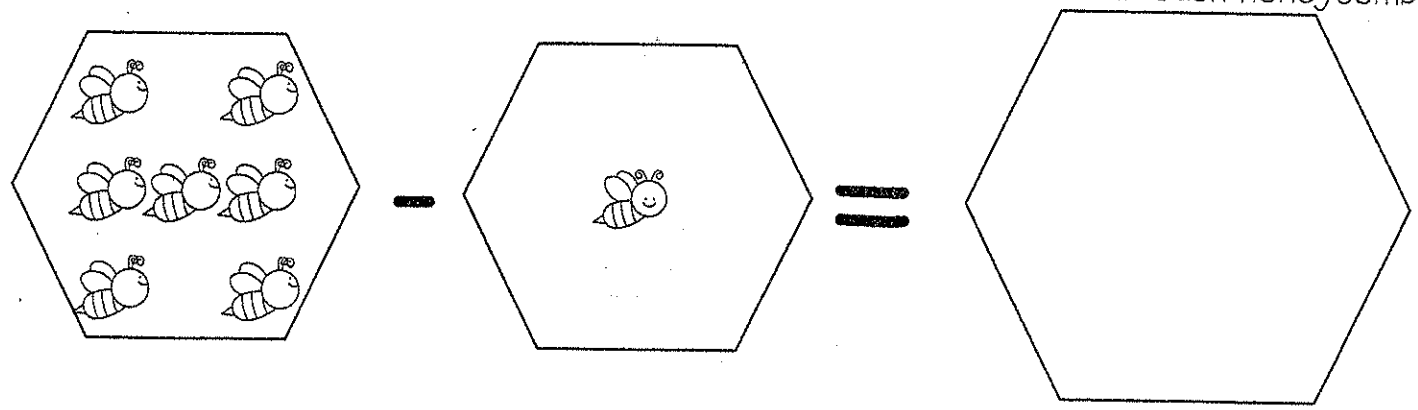

7 - 1 = ___

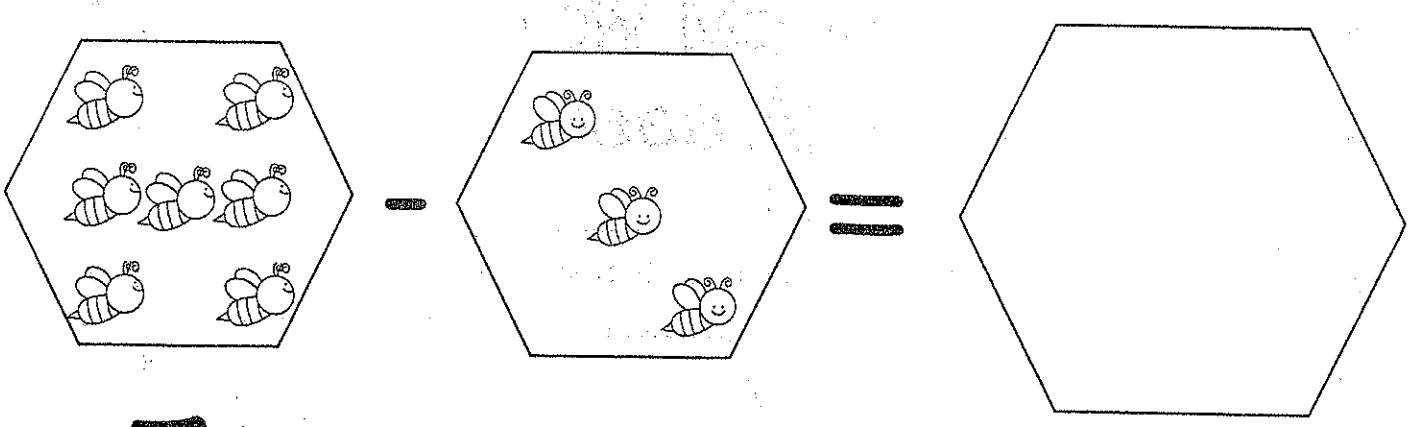

7 - 3 = ___

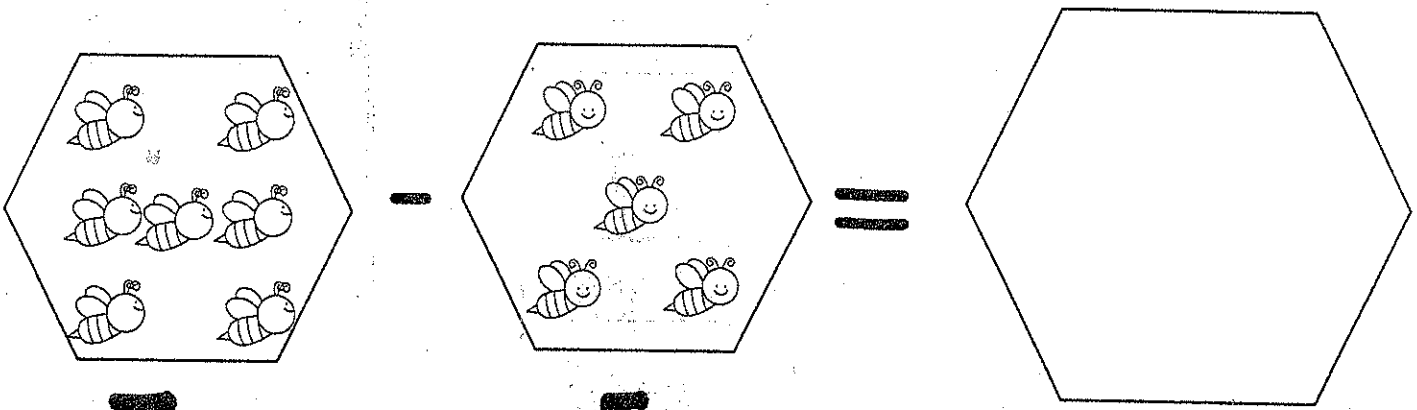

7 - 5 = ___

©Glass Half Full

How Many Bumble Bees Are Left?

Name: _____ Date: _____

Draw out the total amount of bees and record the number of bees in each honeycomb.

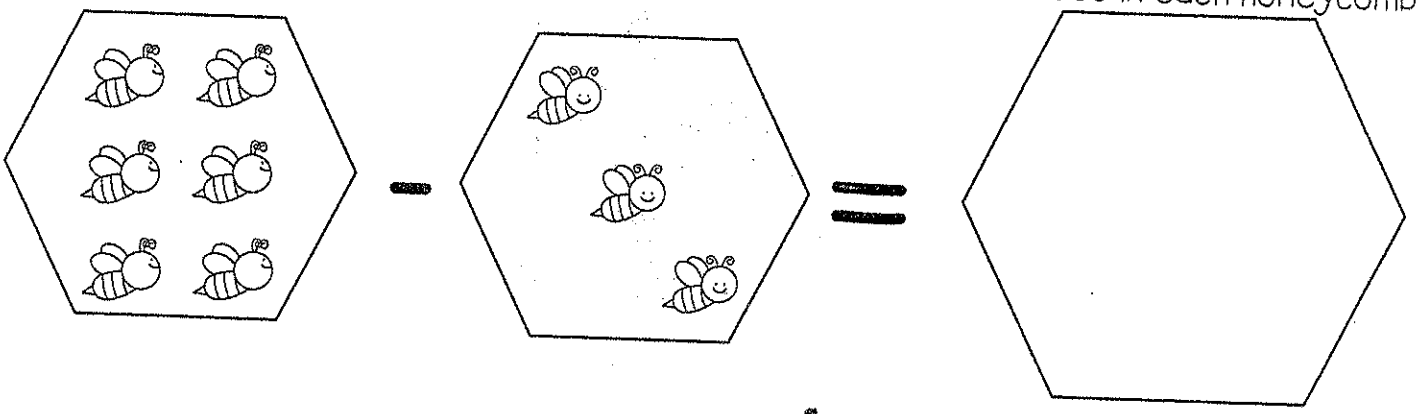

_____ - _____ = _____

١ ٢

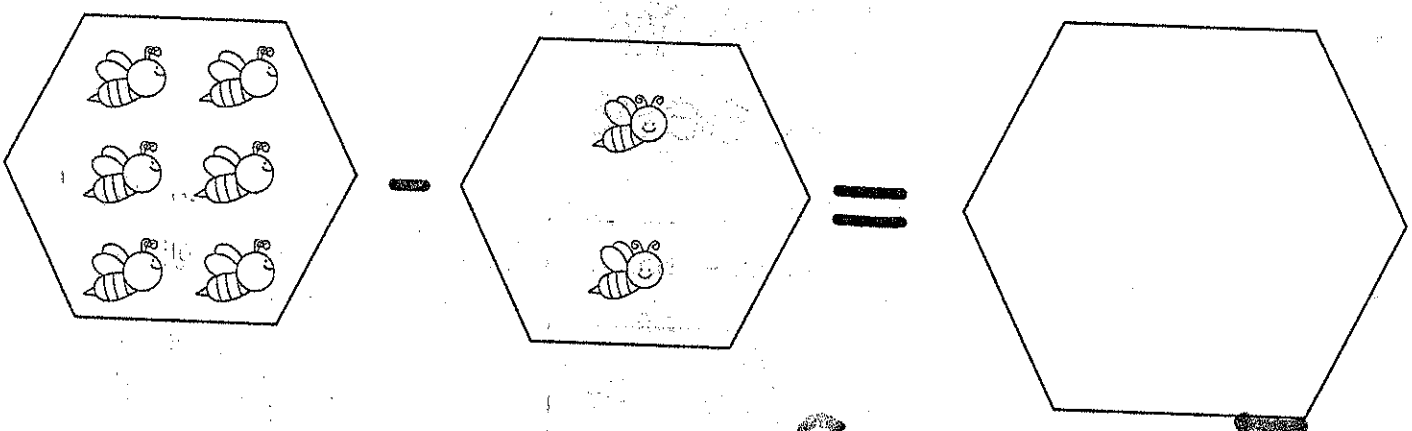

_____ - _____ = _____

٤ ٢

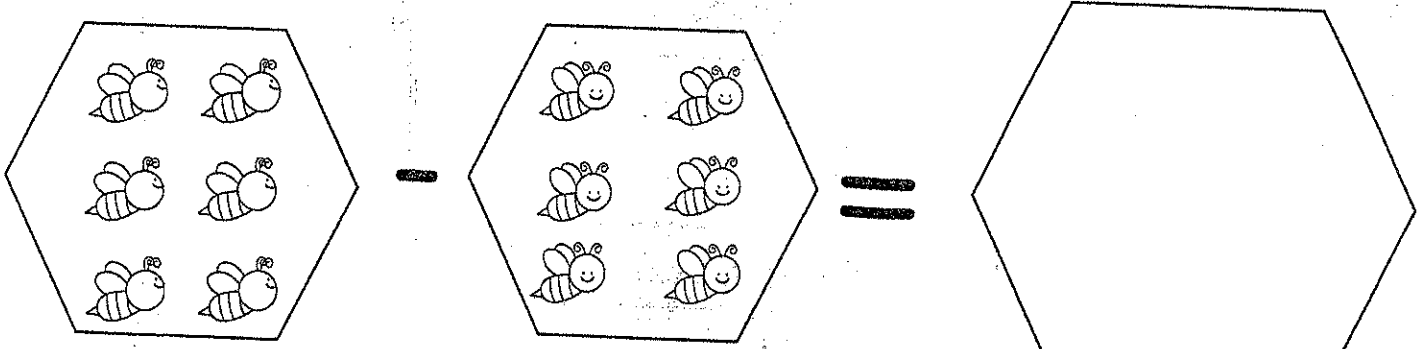

_____ - _____ = _____

٤ ٢

Name _____ Addition to seven

Baskets Of Berries

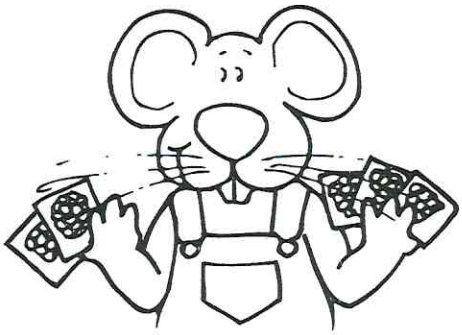

Cut out berries.
Use as counters to solve each problem.
Write answers.

10 − 5 = _____

5 − 1 = _____

8 − 5 = _____

6 − 1 = _____

6 − 0 = _____

3 − 1 = _____

4 − 3 = _____

5 − 2 = _____

7 − 0 = _____

3 − 2 = _____

4 − 2 = _____

9 − 6 = _____

©The Education Center, Inc. • *Teacher's Helper* • *Kindergarten* • April/May/June 1993

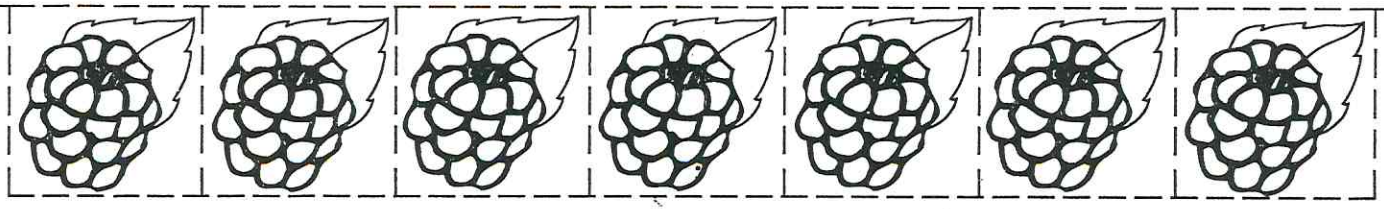

Name _____ Under-The-Sea Serenade/Addition to five

Turtle Tunes

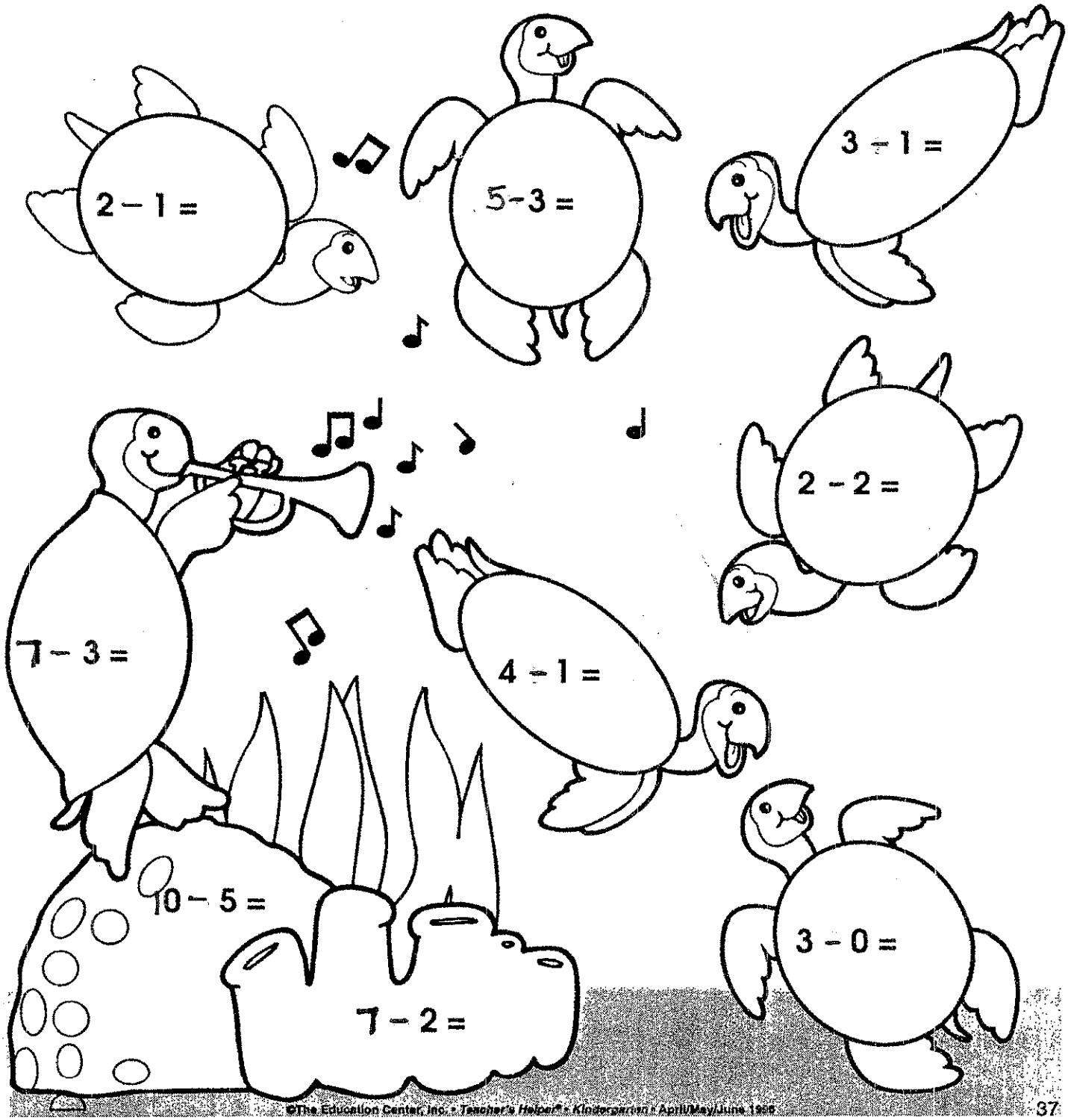

Add.

Color by the code.

3 = green	4 = blue	5 = yellow

©The Education Center, Inc. • Teacher's Helper® • Kindergarten • April/May/June 1996

Name_____ Date_____

MCCK.OA.1 & MCCK.OA.5

3 + 2 = _____

1 + 2 = _____

4 + 0 = _____

1 + 1 = _____

3 - 2 = _____

5 - 4 = _____

2 - 1 = _____

3 - 3 = _____

Name _____

2 bunnies like to hop.

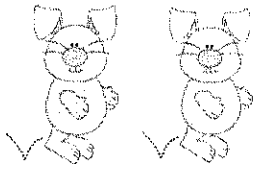

1 bunny likes to drive.

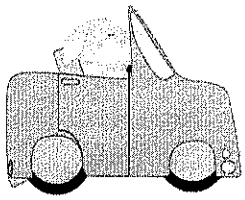

How many bunnies in all?

2 + 1 = _____

1 bunny has a book.

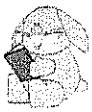

3 bunnies have big pencils.

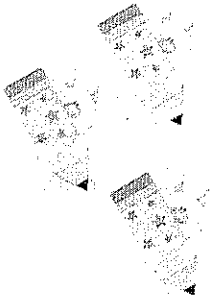

How many bunnies in all?

_____ + _____ = _____

4 flowers are in this jar.

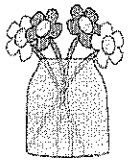

The girl has 1 flower.

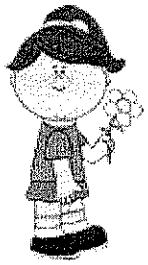

How many flowers in all?

_____ + _____ = _____

Copyright © 2013 Anne Gardner (Common Core Connection)

Name _____

1 chick is in the basket.

3 chicks are in eggs.

How many chicks in all?

1 + 3 = _____

1 bunny has a flower.

4 bunnies have books.

How many bunnies in all?

_____ + _____ = _____

2 bunnies are in hats.

1 bunny is in an egg.

How many bunnies in all?

_____ + _____ = _____

Copyright © 2013 Anne Gardner (Common Core Connection)

Name _____

Read the word problem. Use the pictures to help you read.

Ann has 5 books. She lost 4 books.

How many books does Ann have left?

Draw a picture of the problem. Write an equation on the line.

_____

Show your answer on a ten frame.

Ann has

books left.

Show your answer on a number line.

0 1 2 3 4 5 6 7 8 9 10

© 2015 T Miller: A Kinderteacher Life

Name _____

Read the word problem. Use the pictures to help you read.

Tim has 6 flowers. Mia gives Tim 4 more flowers.

How many flowers does Tim have in all?

Draw a picture of the problem. Write an equation on the line.

_____

Show your answer on a ten frame.

Tim has

flowers in all.

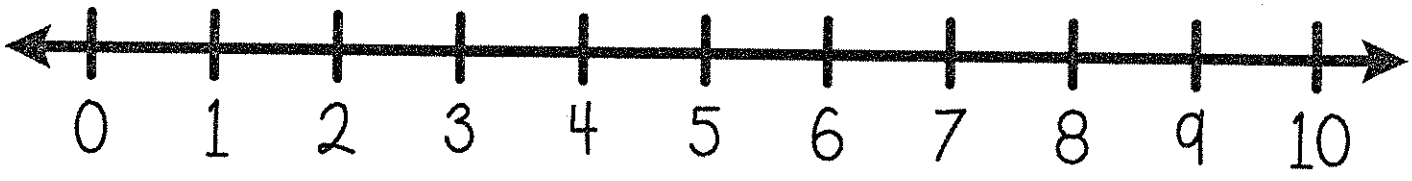

Show your answer on a number line.